Materials for assessing adult numeracy

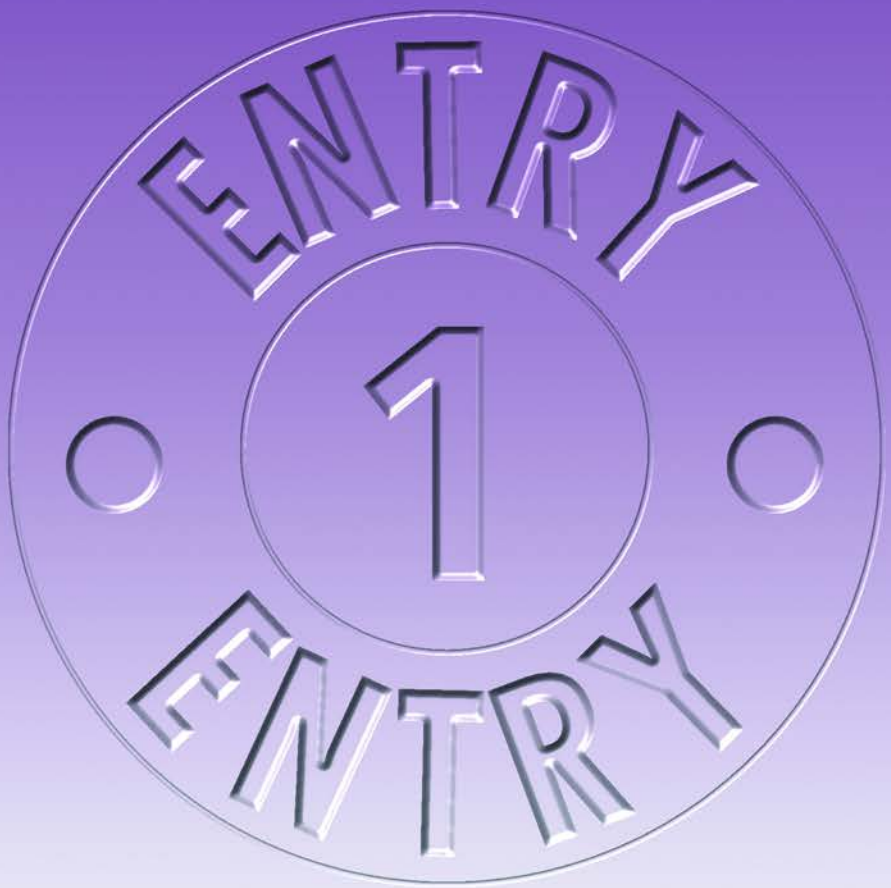

read·write·plus

department for
education and skills
creating opportunity, releasing potential, achieving excellence

1 How many people are there? Write your answer in the box.

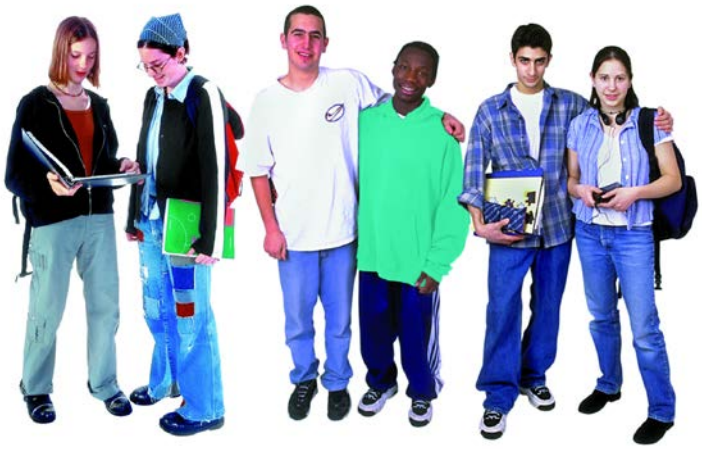

2 Do both car parks have the same number of parked cars? Tick yes or no.

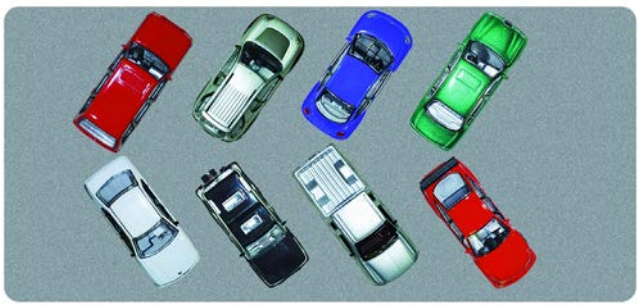

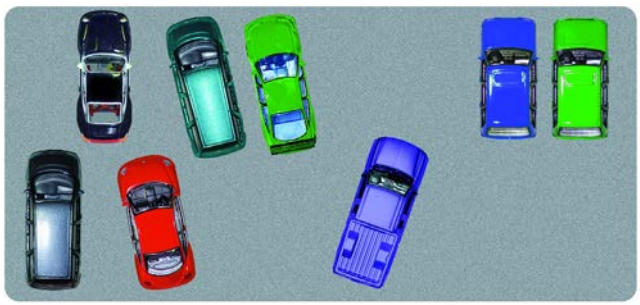

yes ☐

no ☐

3 Write the emergency phone number in the box.

If you need to contact the police, fire brigade, ambulance service or coastguard in an emergency

DIAL _____

4 ▼ Circle the number seven on the keypad.

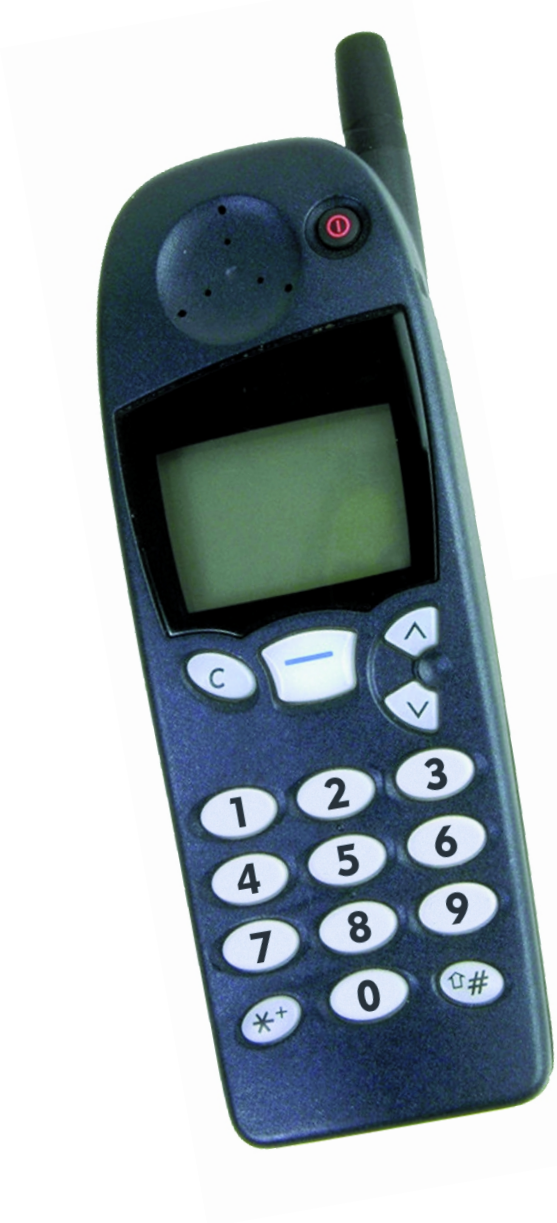

5 Circle the zero on the keypad. ▶

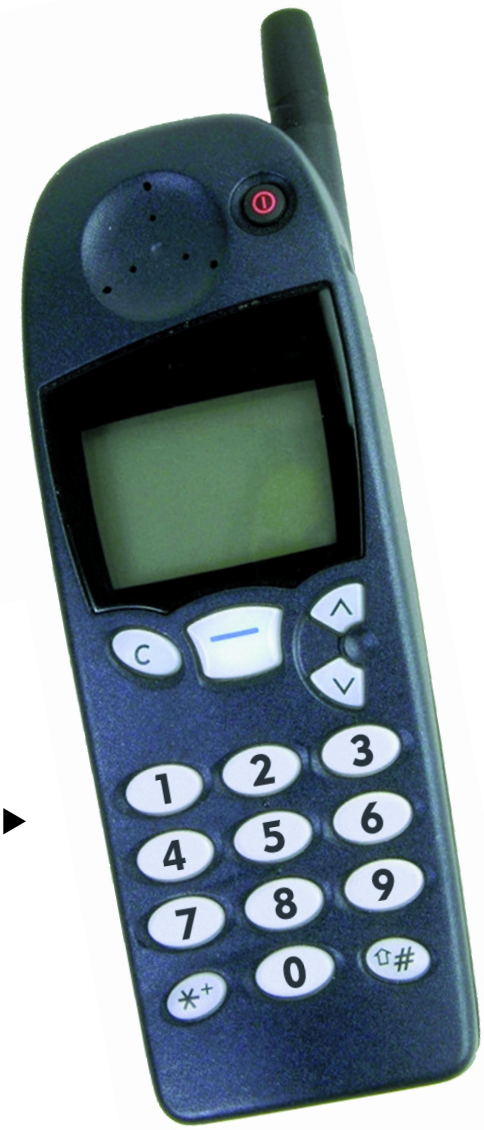

6 You want to go to the third floor. Circle the button you need to press.

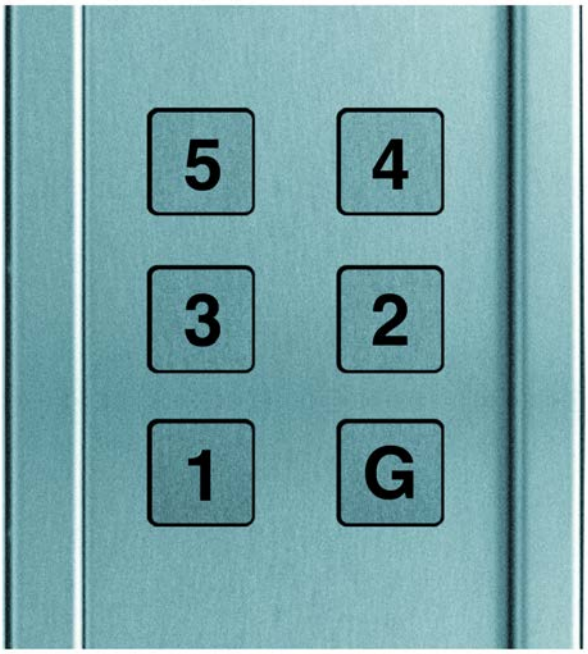

7 Write these numbers in the correct order. The first one has been done for you.

3 ~~0~~ 4 1 2 | 0

8 Write these numbers in the correct order. The first one has been done for you.

8 7 10 ~~6~~ 9 | 6

9 What is 1 more than 8?

10 What is 1 less than 10?

TOTAL

1 Put a circle round the add sign.

+ − =

2 Put a circle round the equals sign.

+ − =

3 What is 3 and 5?

3 + 5 = ☐

4 What do you add to 6 to make 8?

6 + ☐ = 8

5 What number do you add to 3 to make 10?

☐ + 3 = 10

6 Tick the sum that does **not** add up to 8.

4 + 4 ☐

3 + 5 ☐

1 + 5 ☐

2 + 6 ☐

7 What is 7 take away 3?

$7 - 3 = \square$

8 What is 6 take away 0?

$6 - 0 = \square$

9 What do you take away from 8 to leave 3?

$8 - \square = 3$

10 10 take away 4 is the same as 8 take away.....?

$10 - 4 = 8 - \square$

11 Tick the sum that does **not** make 4.

6 − 2 ☐

8 − 4 ☐

9 − 5 ☐

10 − 7 ☐

12 Put in the sign to make this sum correct.

7 ☐ 3 = 10

13 Put in the sign to make this sum correct.

10 ☐ 5 = 5

TOTAL

*Call your tutor before you do this task.

1 **Circle the equals sign on the calculator.**

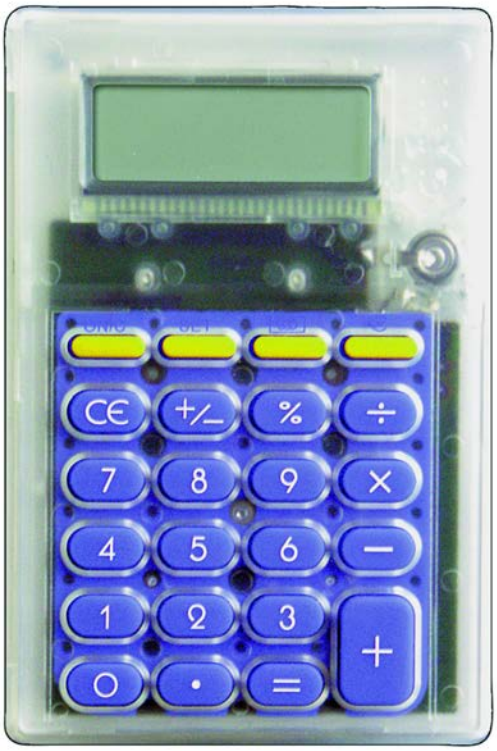

2 **Circle the sign you would press to take one number away from another.**

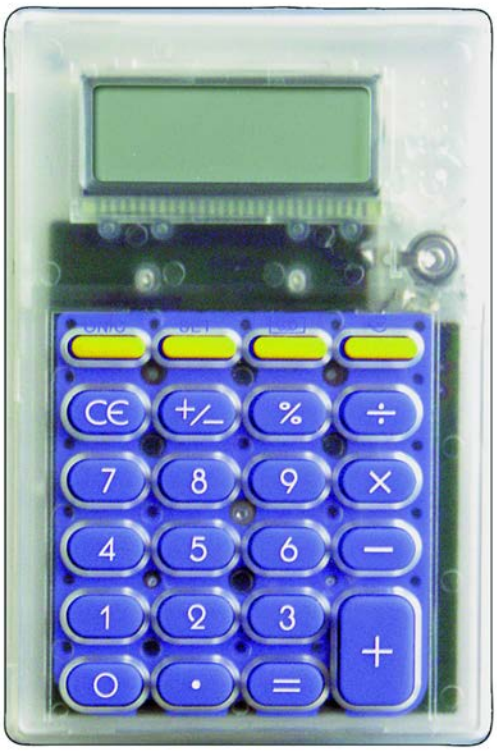

3 Use your calculator to check this sum. Circle the tick (✓) if it is correct. Circle the cross (✗) if it is incorrect.

$9 - 0 = 0$ ✓ ✗

4 Use your calculator to check this sum. Circle the tick (✓) if it is correct. Circle the cross (✗) if it is incorrect.

$4 + 2 + 4 = 10$ ✓ ✗

TOTAL

1 Tick 20p.

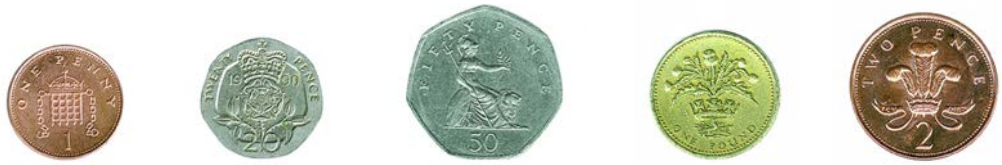

2 Tick 50p.

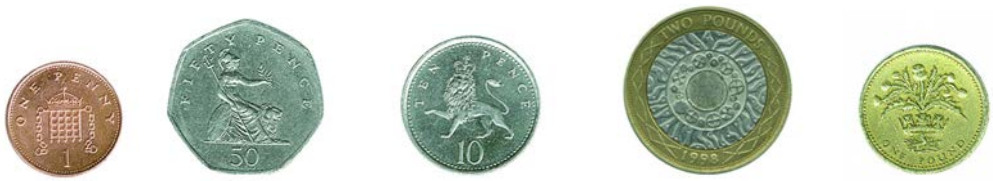

3 Tick £2.

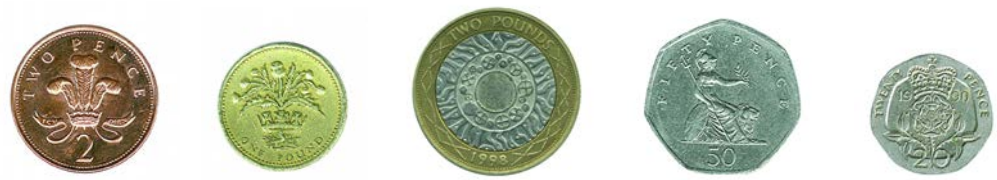

4 Tick **all** the coins you can use in this machine.

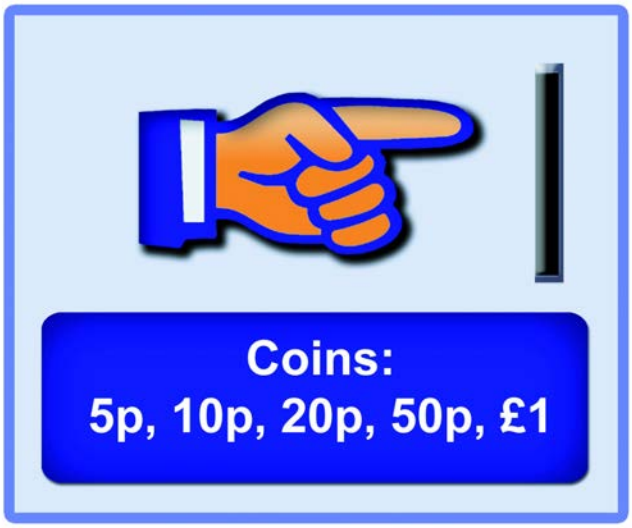

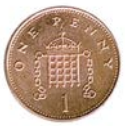

☐

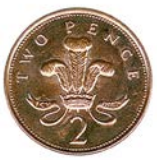

☐

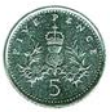

☐

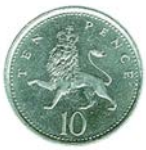

☐

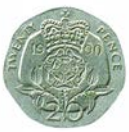

☐

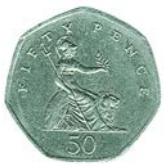

☐

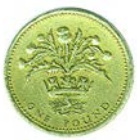

☐

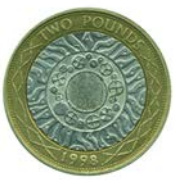

☐

TOTAL ☐

1 Tick the day that comes after Wednesday.

Friday	☐	Tuesday	☐	Thursday	☐

2 Tick the day that comes before Sunday.

Saturday	☐	Monday	☐	Wednesday	☐

TOTAL

1 Tick the biggest postcard.

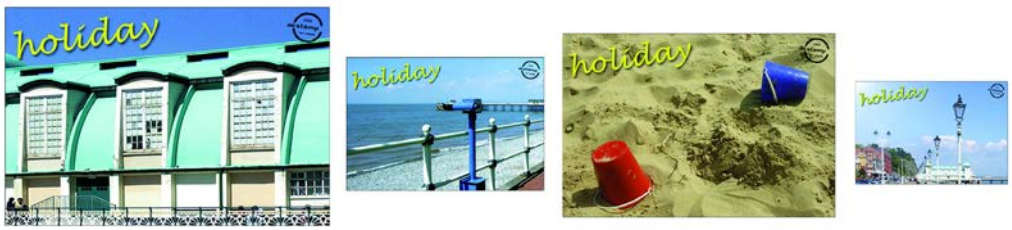

2 Tick the smallest postcard.

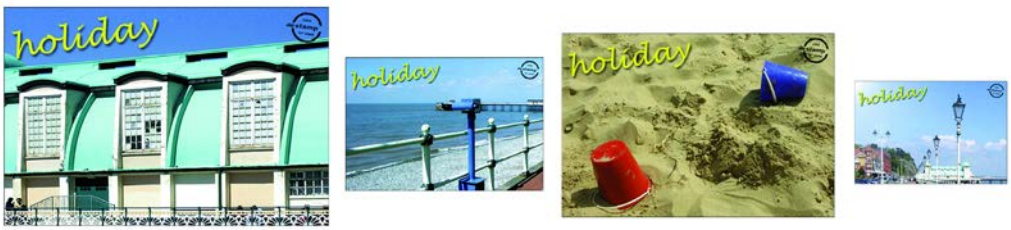

3 Tick the parcel that will go through the letter box.

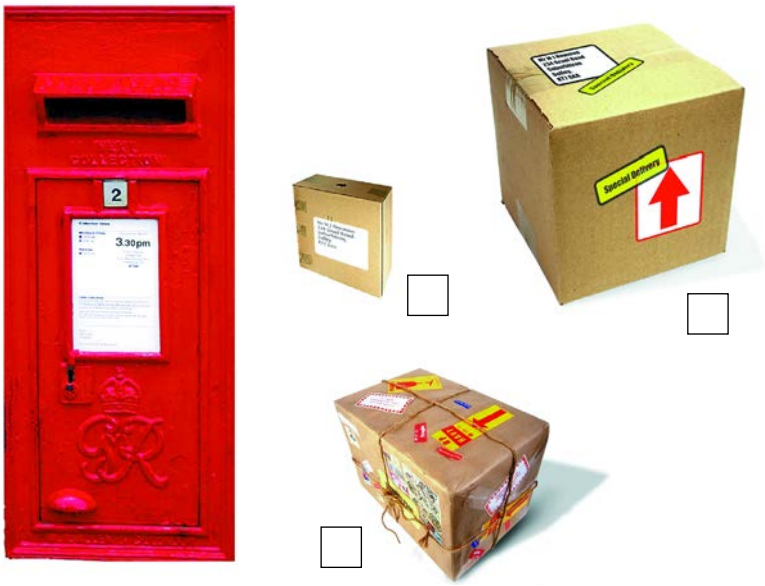

4 Tick the longest piece of rope.

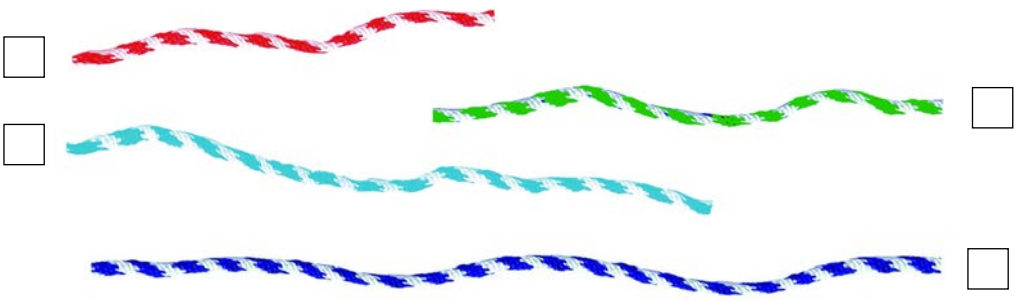

5 Tick the shortest piece of wood.

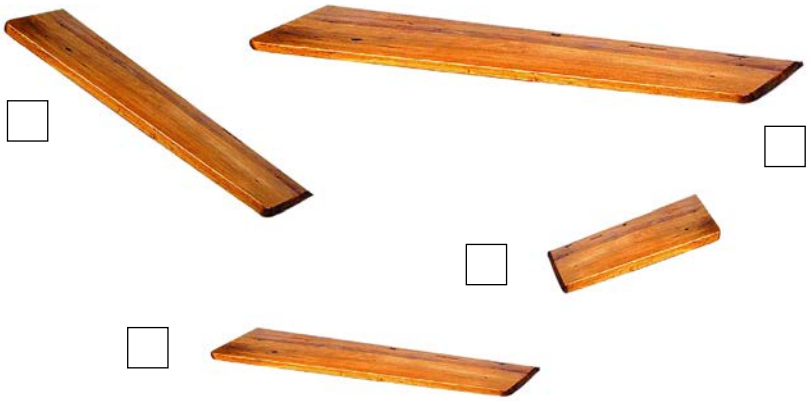

6 Tick the door that is too narrow for the wheelchair.

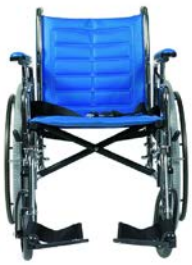

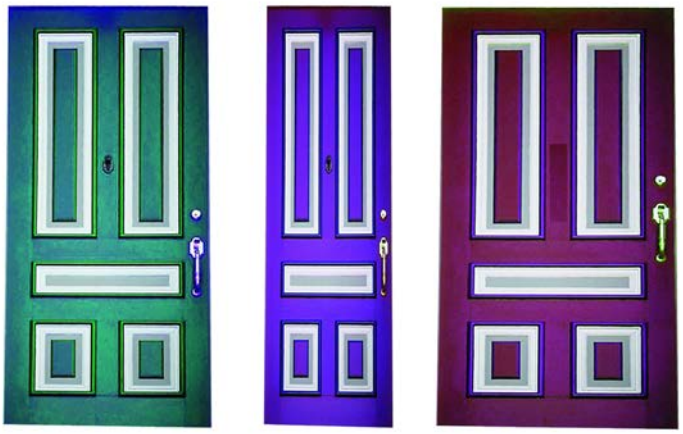

7 Tick the lorry that is too high for the bridge.

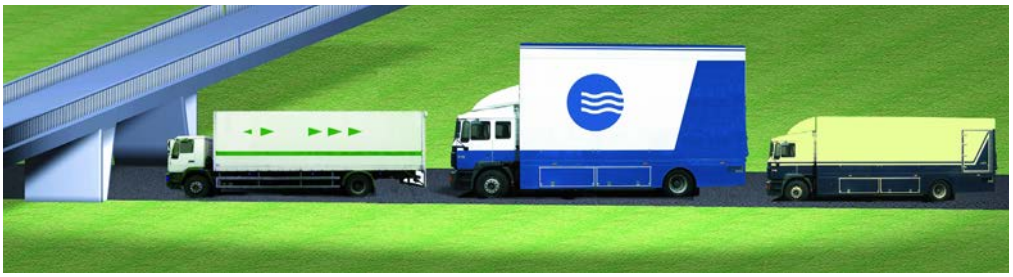

8 Tick the heaviest tin.

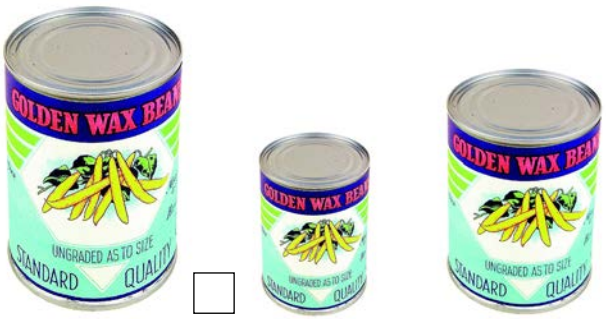

9 Tick the lighter person.

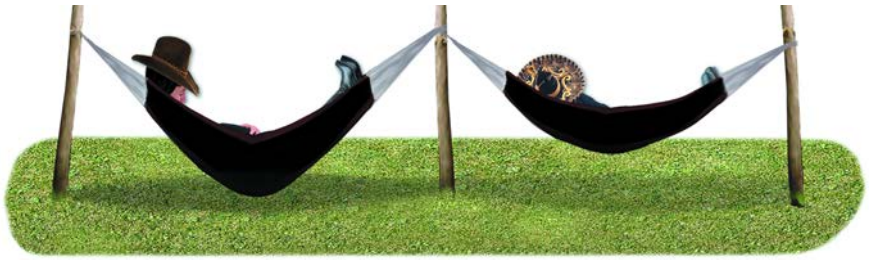

☐ ☐

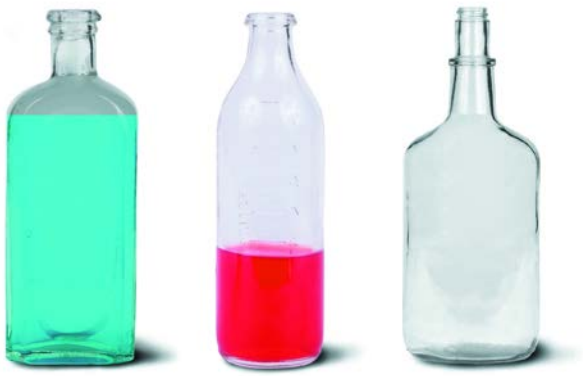

10 Tick the empty bottle.

☐ ☐ ☐

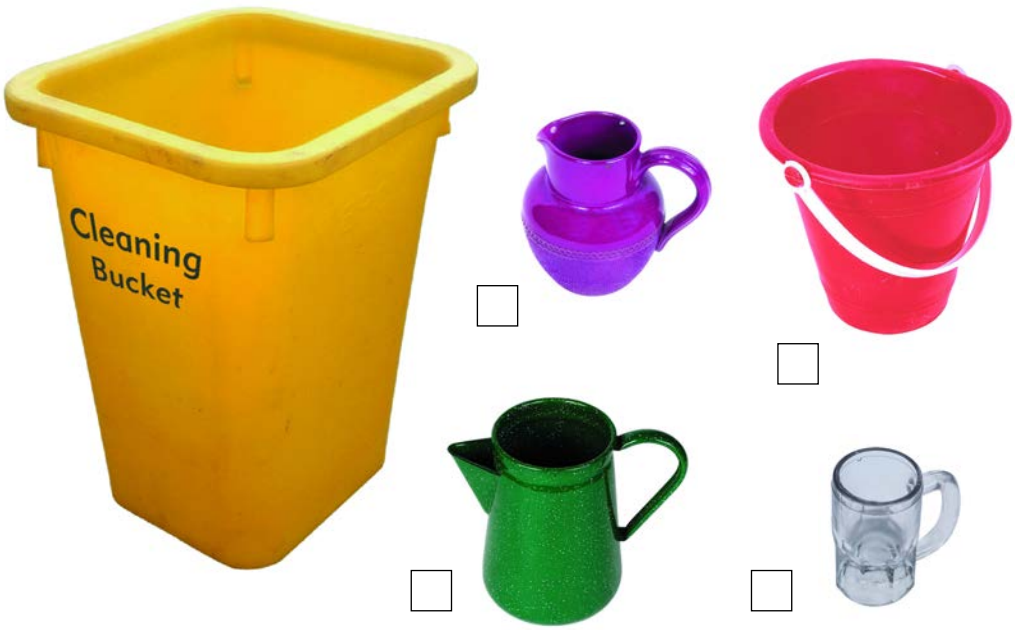

11 Tick the best container to fill the cleaning bucket quickly.

☐ ☐ ☐ ☐

TOTAL ☐

1 Tick the triangle.

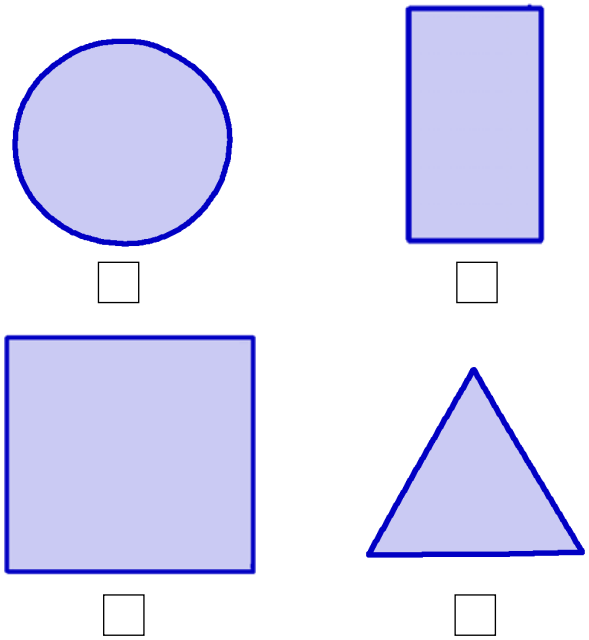

2 Tick the square.

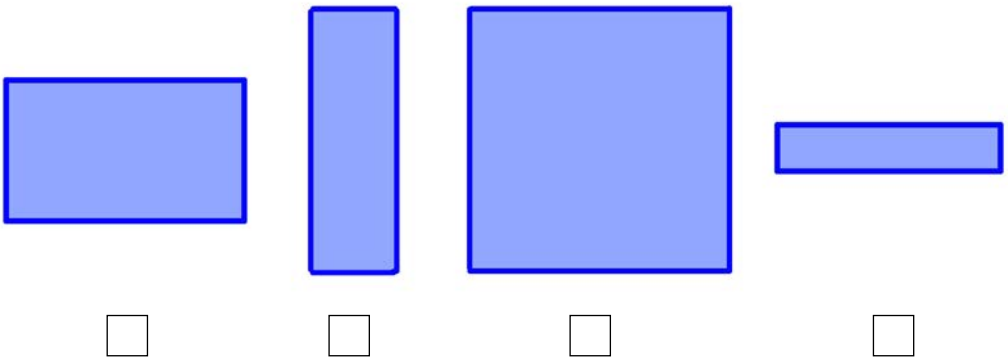

3 Tick the cube.

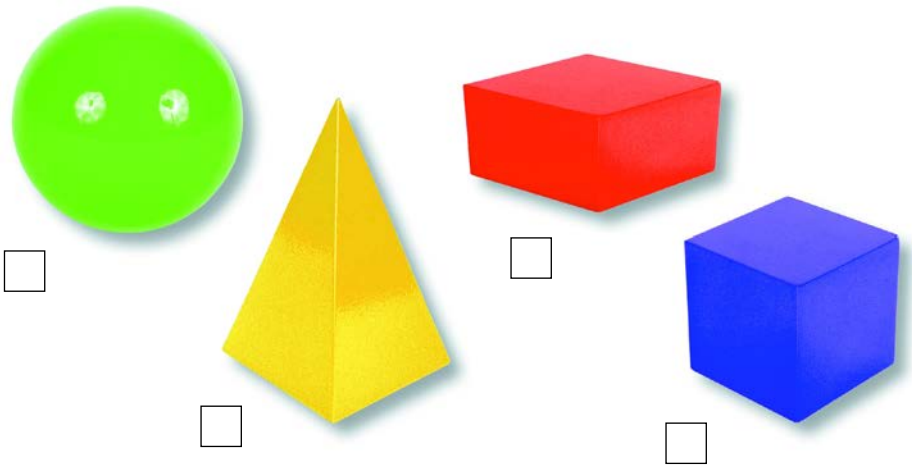

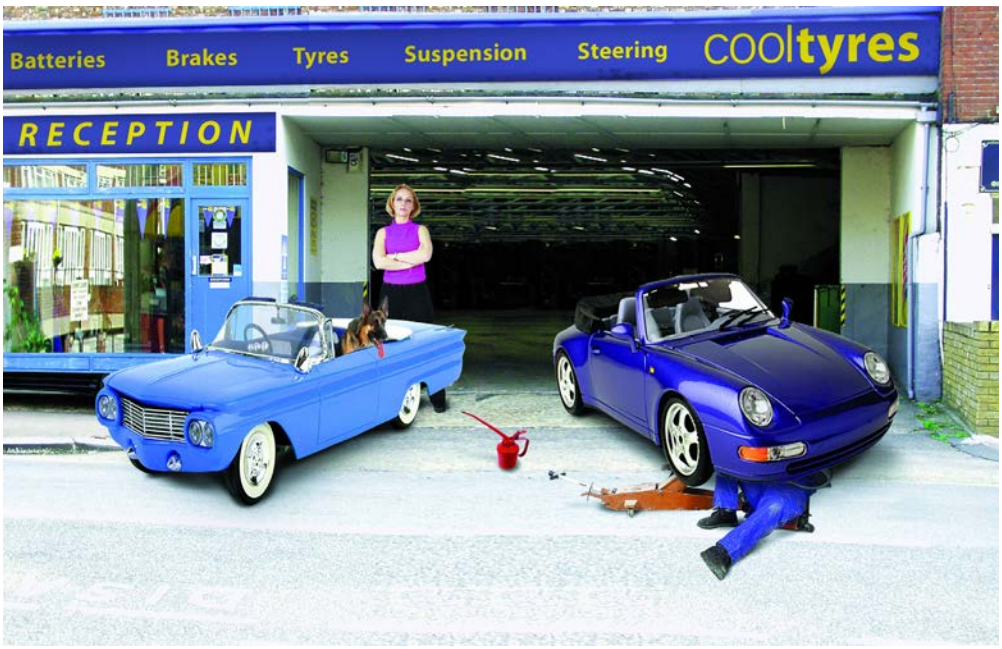

4 Is the man between the 2 cars? yes ☐ no ☐

5 Is the woman behind the car? yes ☐ no ☐

TOTAL

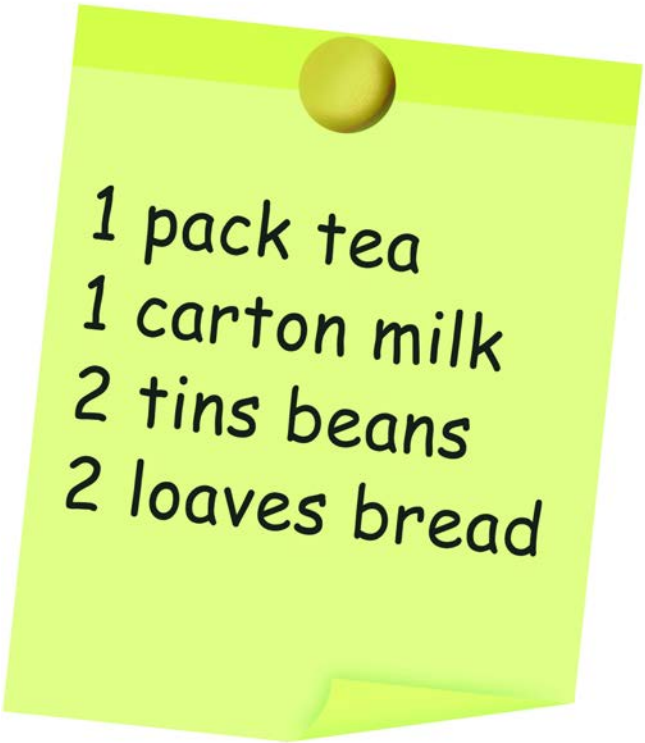

1 How many things will you buy altogether?

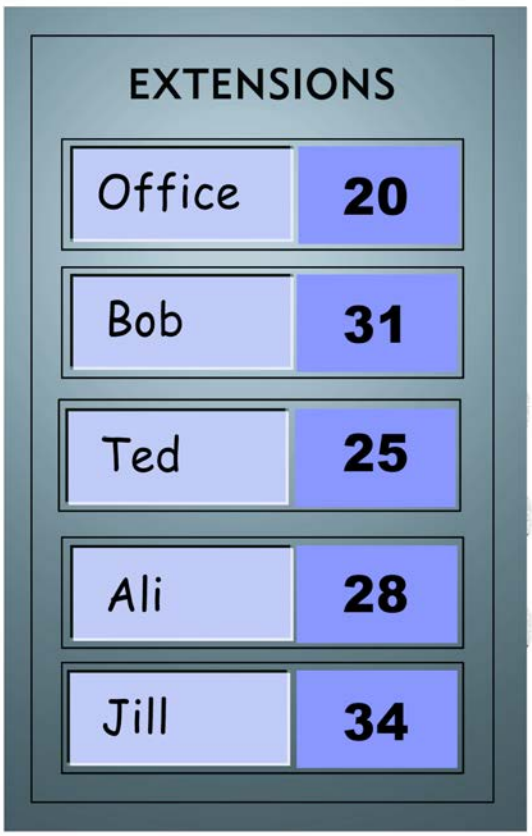

2 What is Ted's extension number?

EXTENSIONS	
Office	20
Bob	31
Ted	25
Ali	28
Jill	34

3 Circle the name of the person playing at number four.

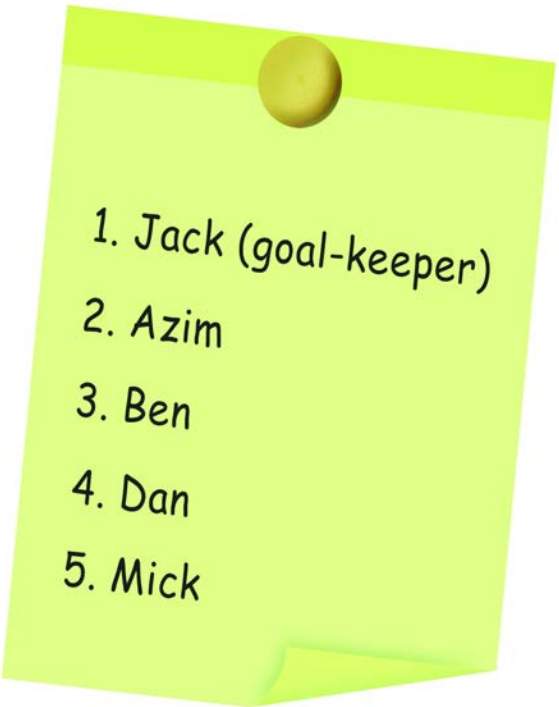

4 Tick all the shapes with straight sides.

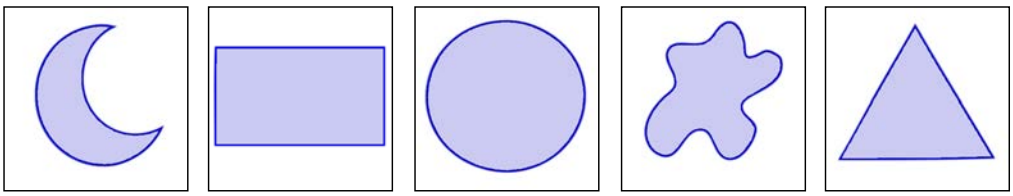

5 Tick all the coins that are worth less than 20 pence.

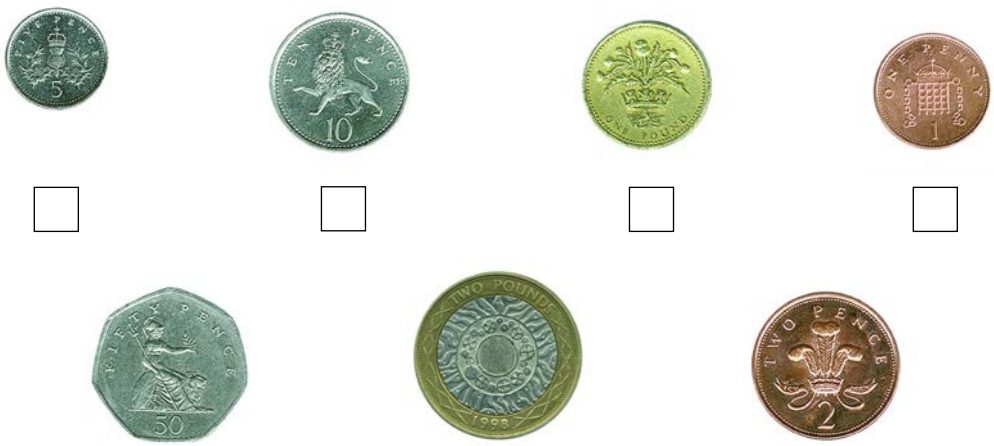

TOTAL

read·write·plus

department for
education and skills
creating opportunity, releasing potential, achieving excellence